Similar Triangles – www.m4ths.com

Question 1

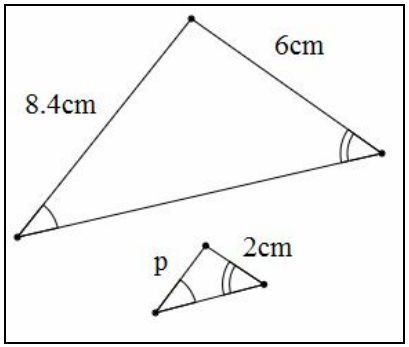

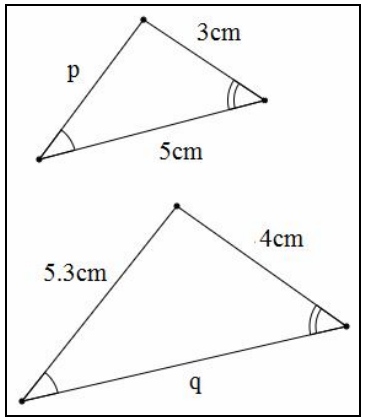

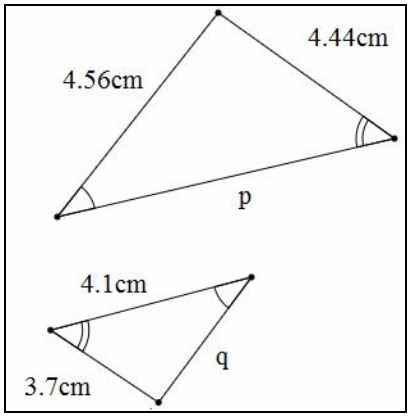

– Find the missing values below given that the two triangles in each box are similar.

Question 2

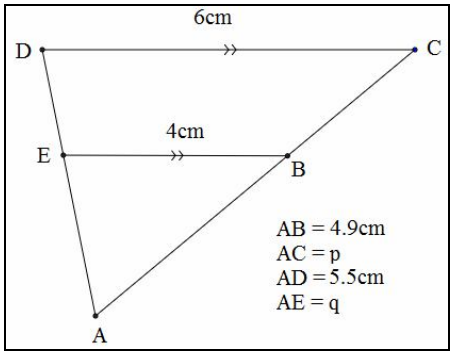

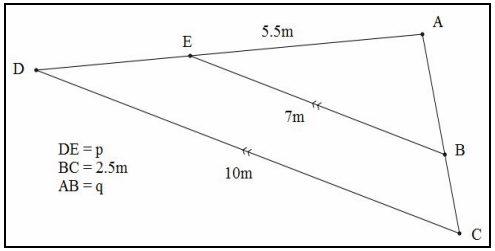

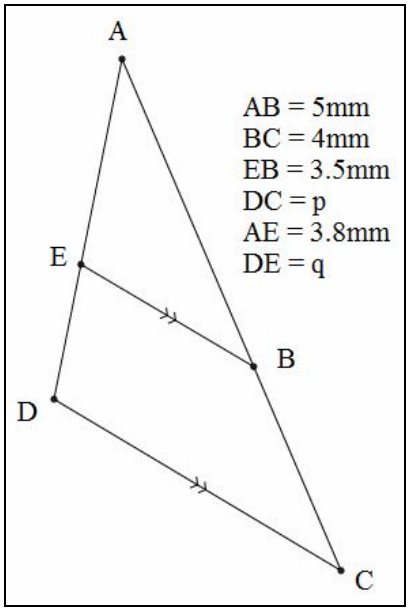

– Find the missing values below given that the two triangles in each box are similar.

Question 3

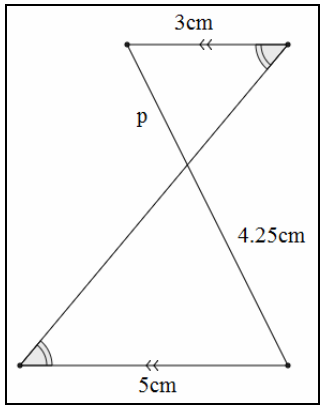

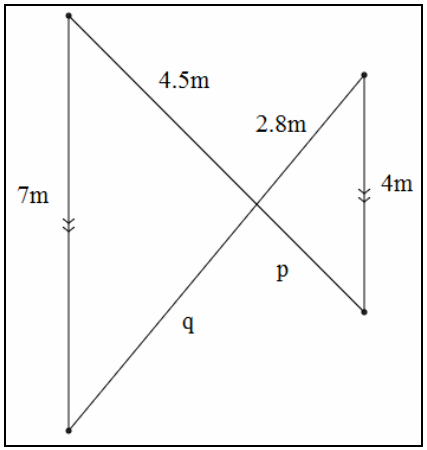

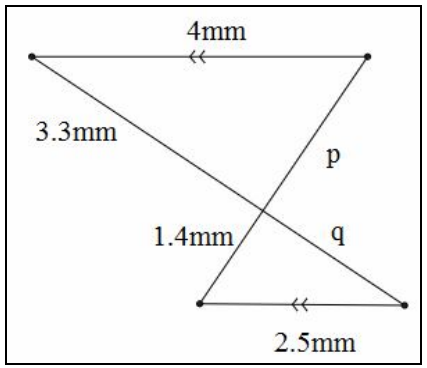

– Find the missing values below given that the two triangles in each box are similar.

Question 4

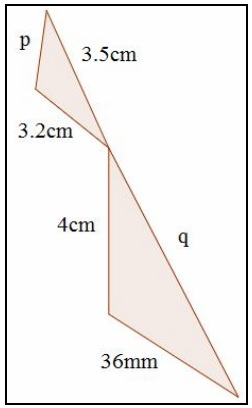

– Find the missing values below given that the two triangles are similar.

Question 5

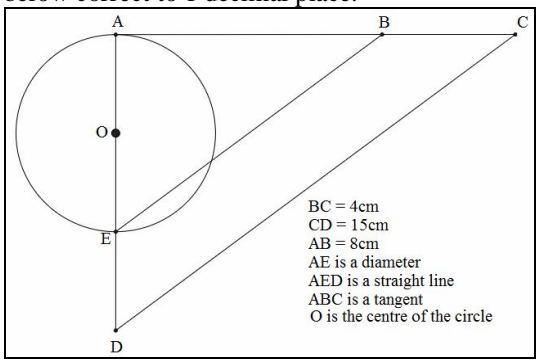

– Find the area of the circle below correct to 1 decimal place.

Question 6

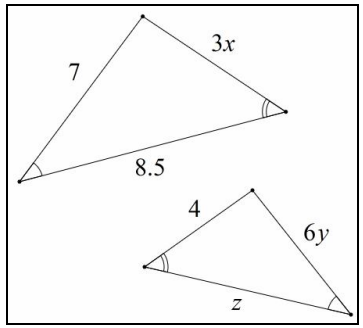

– Given that the two triangles below are similar, express y in terms of z and x.