Sectors and Segments www.m4ths.com

(Give each answer to 1 decimal place where appropriate)

Task 1

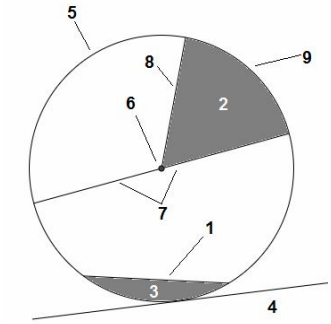

– Naming Circle Parts

Write a number next to each circle part in the table below.

Segment =	Radius =	Chord =
Tangent =	Circumference =	Arc =
Sector =	Diameter =	Centre =

Task 2

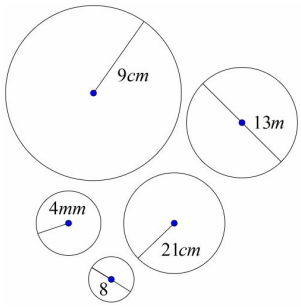

– Area & Circumference of a Circle

Find the area and circumference of each circle below.

Task 3

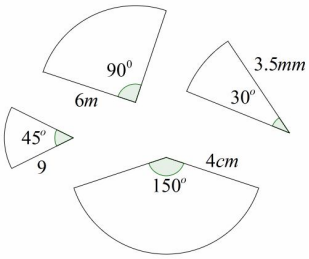

– Arc Length and Sector Area

Find the area, arc length and perimeter of each sector below.

Task 4

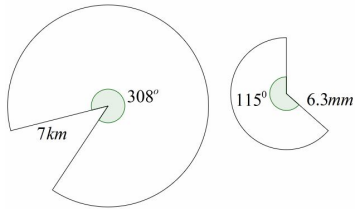

– Arc Length and Sector Area

Find the area, arc length and perimeter of each sector below.

Task 5

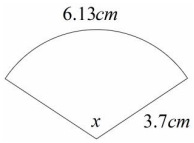

–Sector Area and Angles

Find the area of the sector below.

Task 6

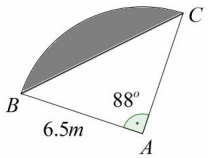

– Arc Length and Sector Area

Find the area of the grey segment below.

Sectors and Segments www.m4ths.com

(Give each answer to 1 decimal place where appropriate)

Task 1

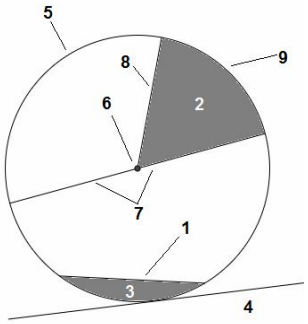

– Naming Circle Parts

Write a number next to each circle part in the table below.

Segment =	Radius =	Chord =
Tangent =	Circumference =	Arc =
Sector =	Diameter =	Centre =

Task 2

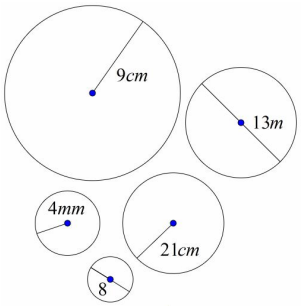

– Area & Circumference of a Circle

Find the area and circumference of each circle below.

Task 3

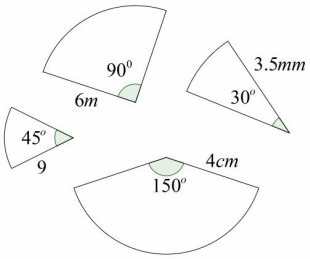

– Arc Length and Sector Area

Find the area, arc length and perimeter of each sector below.

Task 4

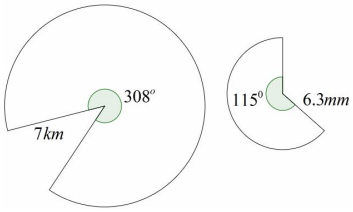

– Arc Length and Sector Area

Find the area, arc length and perimeter of each sector below.

Task 5

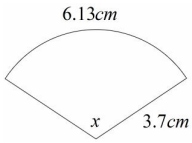

–Sector Area and Angles

Find the area of the sector below.

Task 6

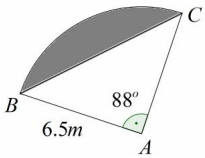

– Arc Length and Sector Area

Find the area of the grey segment below.

Sectors and Segments www.m4ths.com

(Give each answer to 1 decimal place where appropriate)

Task 1

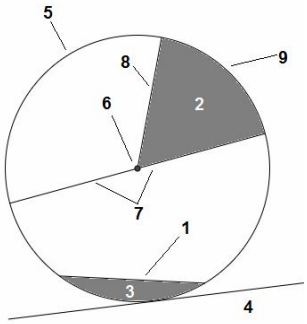

– Naming Circle Parts

Write a number next to each circle part in the table below.

Segment =	Radius =	Chord =
Tangent =	Circumference =	Arc =
Sector =	Diameter =	Centre =

Task 2

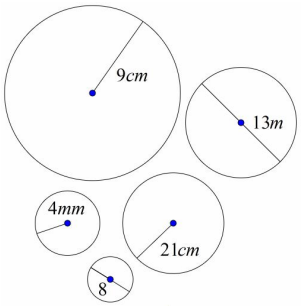

– Area & Circumference of a Circle

Find the area and circumference of each circle below.

Task 3

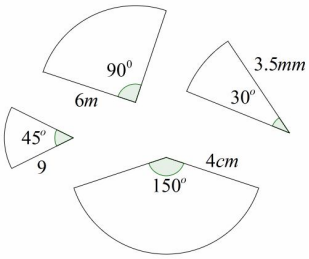

– Arc Length and Sector Area

Find the area, arc length and perimeter of each sector below.

Task 4

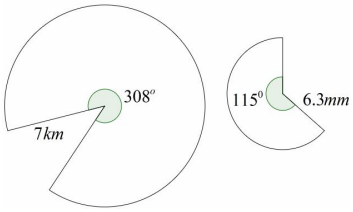

– Arc Length and Sector Area

Find the area, arc length and perimeter of each sector below.

Task 5

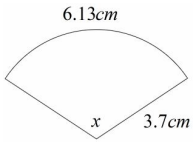

–Sector Area and Angles

Find the area of the sector below.

Task 6

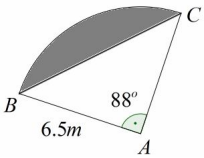

– Arc Length and Sector Area

Find the area of the grey segment below.