Plans and Elevations – www.m4ths.com

Draw the plan view, front elevation and side elevation of each shape on the square paper given.

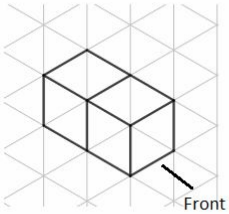

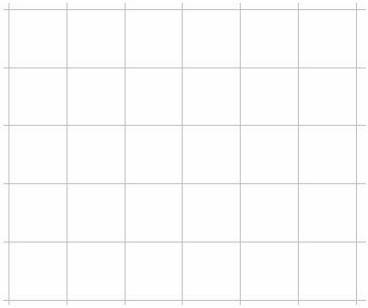

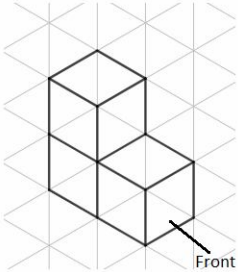

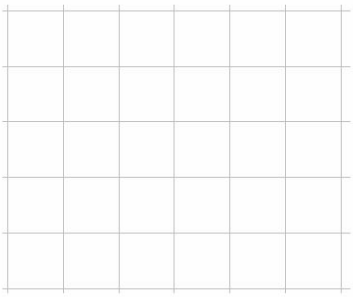

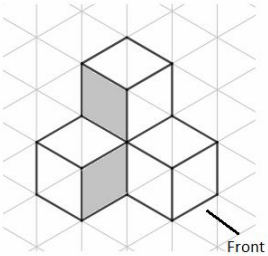

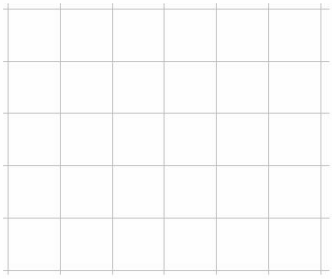

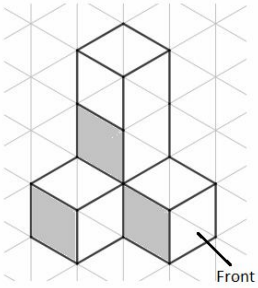

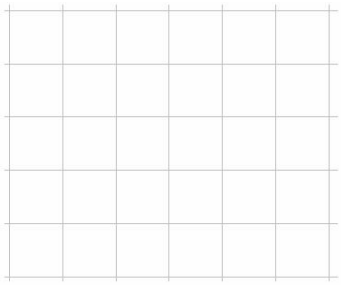

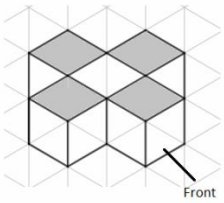

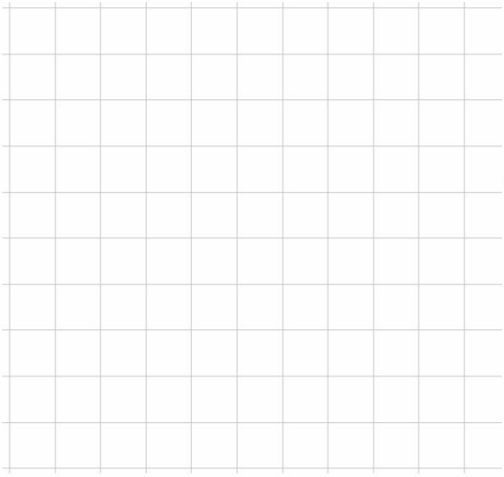

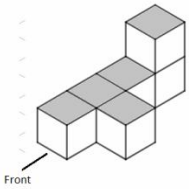

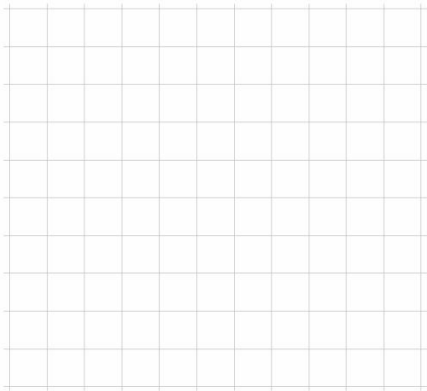

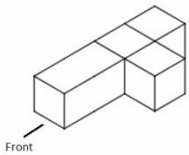

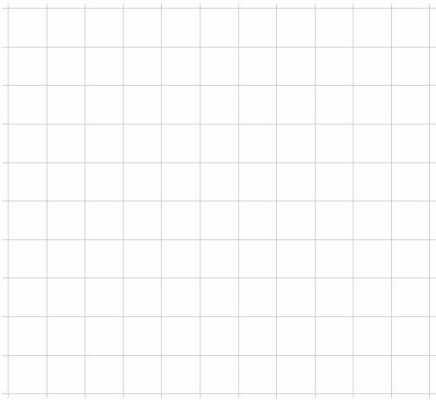

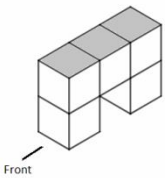

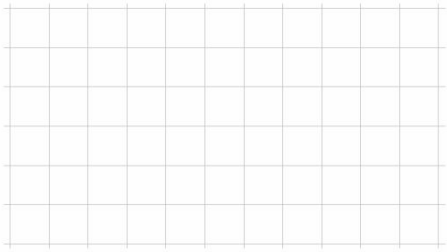

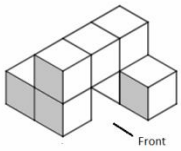

(The shape has a total of 7 cubes)

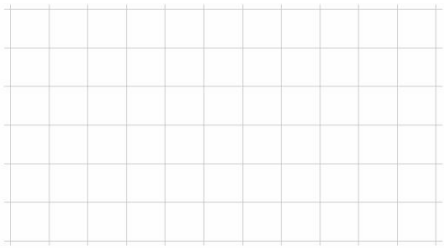

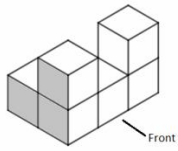

(The shape has a total of 7 cubes)

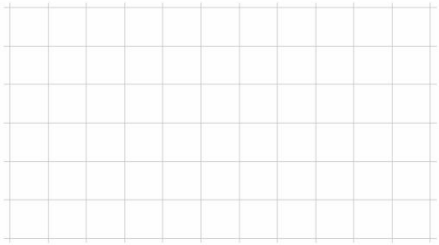

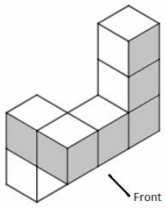

(There are a total of 8 cubes)

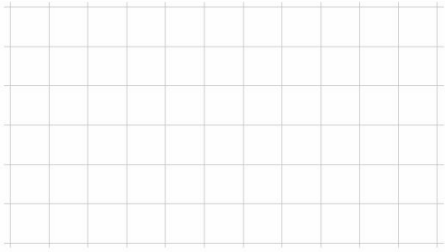