Area of a Triangle $\left(\frac{1}{2}ab\sin C\right)$ www.m4ths.com

(1)

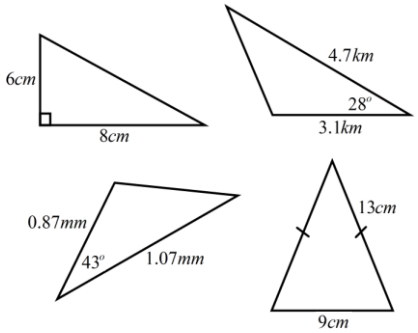

Find the area of each triangle giving your answers to 1 decimal place where appropriate.

(2)

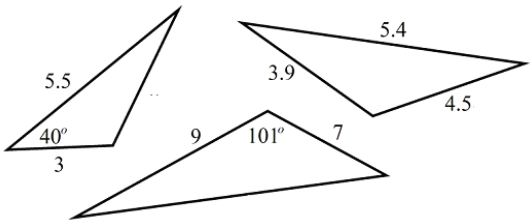

Find the area of each triangle below giving your answer to 1 decimal place. Be careful with one of them! (Hint…..Cosine…)

(3)

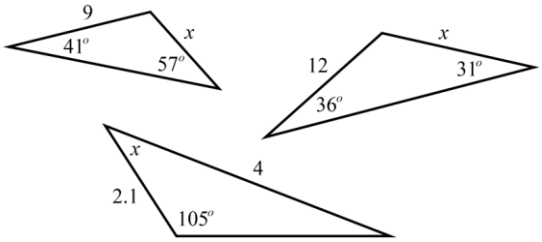

Find the area of each triangle below giving your answer to 1 decimal place. You may need to do some work on them first!

(4)

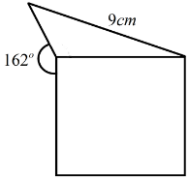

The diagram below shows a square with a triangle attached to one side. The triangle and the square share one side length. Given that the area of the square is $49cm^2$, find the area of the triangle as a percentage of the area of the square. Round your answer to the nearest one percent.

(5)

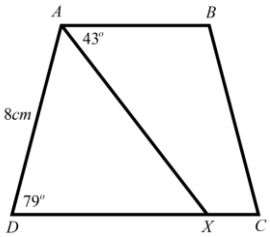

Below is a picture of the isosceles trapezium $ABCD$. The line BX is perpendicular to the line DC, $\angle BAX = 43^o$ and $\angle ADX = 79^o$.

(a) Find the length of the line AX.
(b) Find the area of ΔADX
(c) Find the area of the quadrilateral

Area of a Triangle $\left(\frac{1}{2}ab\sin C\right)$ www.m4ths.com

(1)

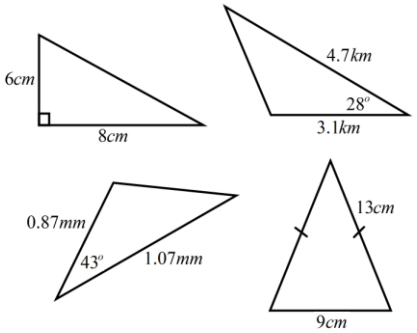

Find the area of each triangle giving your answers to 1 decimal place where appropriate.

(2)

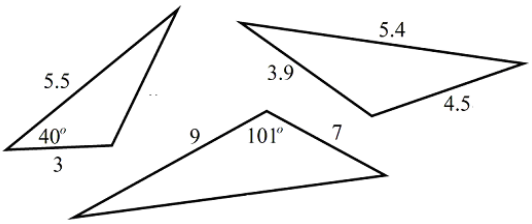

Find the area of each triangle below giving your answer to 1 decimal place. Be careful with one of them! (Hint…..Cosine…)

(3)

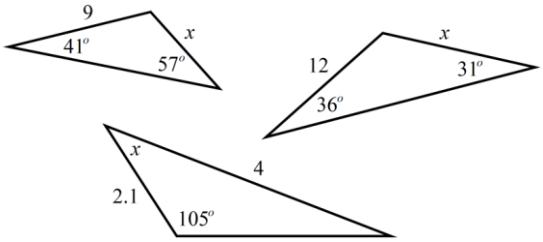

Find the area of each triangle below giving your answer to 1 decimal place. You may need to do some work on them first!

(4)

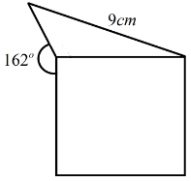

The diagram below shows a square with a triangle attached to one side. The triangle and the square share one side length. Given that the area of the square is $49cm^2$, find the area of the triangle as a percentage of the area of the square. Round your answer to the nearest one percent.

(5)

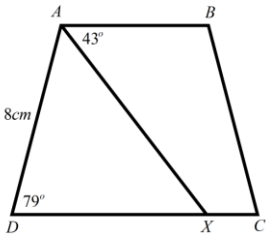

Below is a picture of the isosceles trapezium $ABCD$. The line BX is perpendicular to the line DC, $\angle BAX = 43^o$ and $\angle ADX = 79^o$.

(a) Find the length of the line AX.
(b) Find the area of ΔADX
(c) Find the area of the quadrilateral