www.m4ths.com Card Sort Instructions

Decide on your operation and complete each table.

Multiplication/ Subtraction/Addition/Division

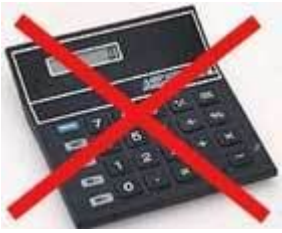

Table 1

	3	0	-4	9	10	2	-1	7	11	-6	12	8	-5
4													
-5													
-11													
10													
0													
2													
-6													
3													
-7													
1													
8													
-12													
9													

Table 2

	4	0	-9	-1	10	3	8	11	-2	12	7	-6	-5
-1													
12													
5													
-11													
2													
0													
3													
-10													
-4													
8													
-6													
-7													
9													

Table 3

	3^3	0	4^3	9	1	2	1^2	7	-9	-6	12	8^2	-5
-4^2													
-5													
-11													
10													
0													
2^3													
-6													
-3^2													
-7													
-1^3													
8													
-12													
9													

Table 4

	-3	0.8	0	0.6	0.1	-2	2^3	0.5	1.1	-1	3	0.3	3^2
-0.2													
1.2													
0													
0.02													
0.25													
0.5													
-0.5													
-1													
5													
0.12													
-0.3													
10													
-1.1													

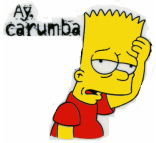

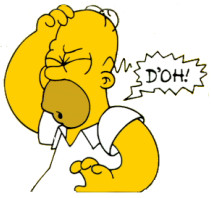

Answers Table 1

Multiplication

Addition

Subtraction

Division

Answers Table 2

Multiplication

Addition

Subtraction

Division

Answers Table 3

Multiplication

Addition

Subtraction

Division

Answers Table 4

Multiplication

Addition

Subtraction

Division