Pie Charts 2 www.m4ths.com

Task 1 – Knowing % and Fractions

(1) Write each of the following as a simplified fraction:
(a) 90º as a fraction of 360º
(b) 60º as a fraction of 360º
(c) 45º as a fraction of 360º
(d) 120º as a fraction of 360º
(e) 270º as a fraction of 360º
(f) 180º as a fraction of 360º
(g) 75º as a fraction of 360º

(2) Write each of the following as a percentage:
(a) 90º as a percentage of 360º
(b) 36º as a percentage of 360º
(c) 72º as a percentage of 360º
(d) 180º as a percentage of 360º
(e) 144º as a percentage of 360º
(f) 126º as a percentage of 360º

Task 2 – Interpreting Pie Charts

(1)

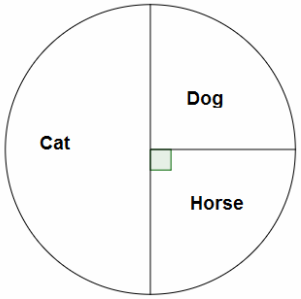

The pie chart below shows information about peoples favourite animals.

(a) What fraction chose horse?
(b) What percentage didn't choose dog?
(c) What fraction chose cat?
(d) What is the ratio of people who chose cat to people who chose dog?

(2) In a survey 45 people were asked about their favourite food. When the pie chart was drawn the sector representing chips was 40º. How many people chose chips as their favourite food?

(3)

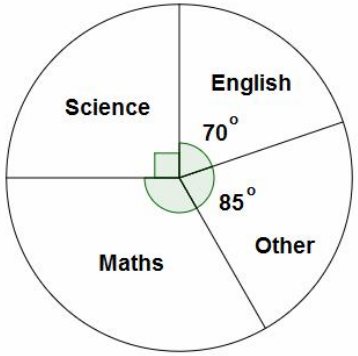

72 students were asked about their favourite school subject. The pie chart shows the results below.

(a) Calculate 360 ÷ 72.
(b) How can you use your answer to part (a) to help with this question?
(c) How many people chose English?
(d) How many people chose Maths?
(e) What percentage of the students didn't choose Science?

(3)

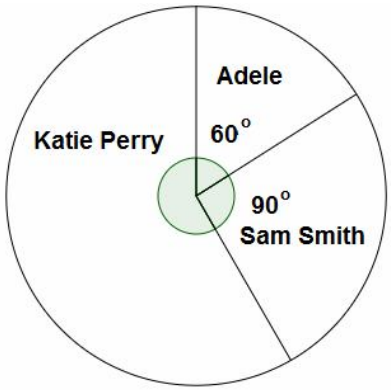

At school a survey was conducted about people's favourite musicians. The pie chart below shows the results. Given that 14 people liked Adele:
(a) Find how many people were surveyed.
(b) Find how many like Sam Smith.
(c) Find how many liked Katie Perry.
(d) Find how many liked One Direction.
(e) Write down the ratio of people who like Adele to the people who liked the other 2 artists

(4)

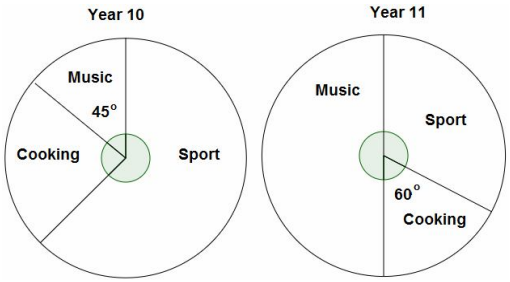

The pie chart shows information about after school clubs at a High School.
There are 120 students in Year 10 and the same number in Year 11. 25% of year 10s did cooking One in two year 11s did music

How many more students in Year 10 did sport than students in Year 11?

(5)

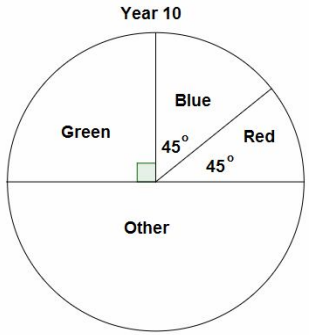

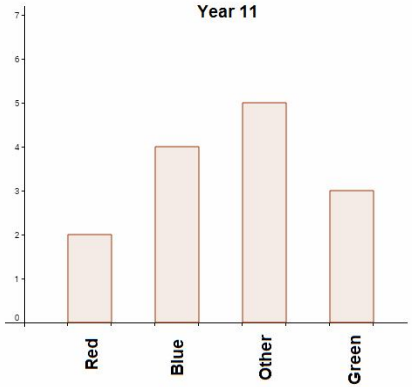

Year 10 and Year 11 were surveyed about their favourite colour. Given that 10 year 10 students chose Green, how many more year 10 chose Red than Year 11?

(6) A Pie chart has two sections, Chips and Pizza. The ratio of Chips to Pizza is 2:1. Draw and accurate pie chart to represent this information.

(7) A survey was conducted to find peoples favourite foods. Draw an accurate pie chart using the following information gathered below:
1 in 6 of the people asked chose Pizza.
25% of those asked chose Chips.
The ratio of those choosing Burgers to those choosing Pizza n the survey was 2:1
The rest of the people asked chose Hot Dogs.

(8)

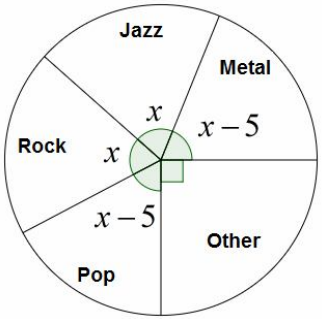

The pie chart below shows information about people's favourite type of music.

(a) How many degrees does Other represent?
(b) Explain why $4x-10=270$.
(c) Given that 18 people chose Other, find out how many people chose Pop, chose Rock, chose Jazz and chose Metal.
(d) Write down the ratio of people who chose Jazz to people who chose Other.

(9) Draw a fully labelled pie chart using the information in the table below

Favourite Colour	Frequency	Degrees	Total Degrees
Red	17		
Blue		115º	
Yellow	4	20º	
Black		80º	
Other			360º